KEMBA Credit Union

let's count

Circle the correct number below each group of objects.

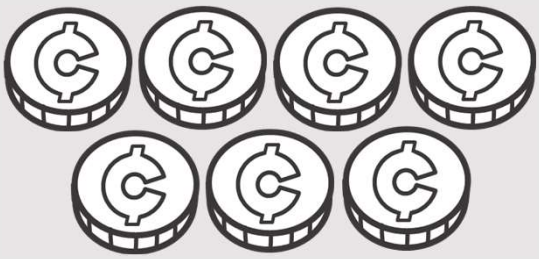

6 7 9

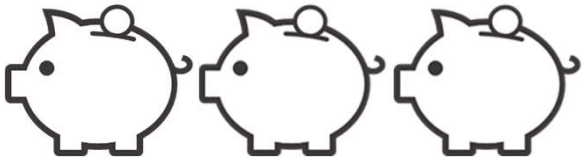

2 3 4

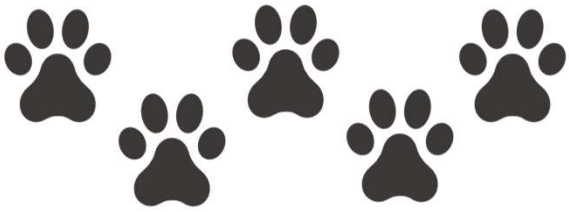

4 5 7

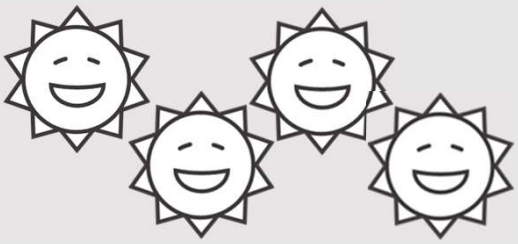

3 5 7

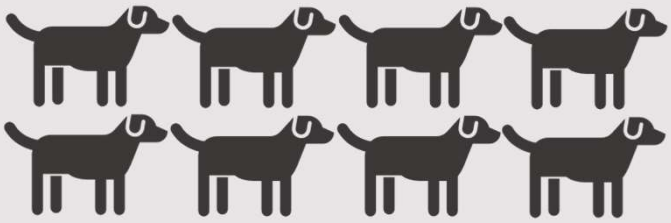

6 8 10

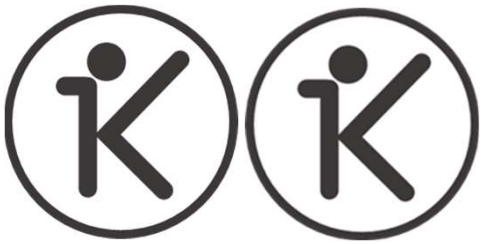

1 2 4

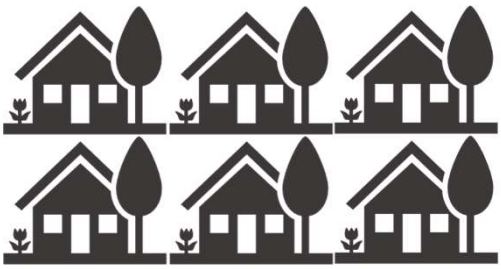

6 8 10

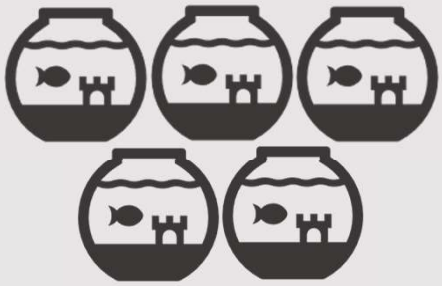

3 5 6

MyKEMBA.org